NAME _____ DATE _____

MATCH THE FOLLOWING

1. John has 5 green grapes and 7 purple grapes. How many grapes does John have?

2.

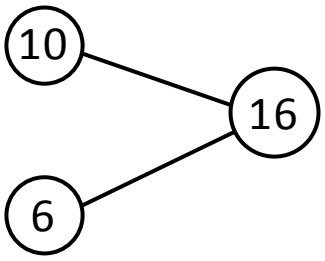

3. 6 + 5 = 11

4. In a park , there are 7 benches to the left and 8 benches to the right. How many benches are there in the park?

5.

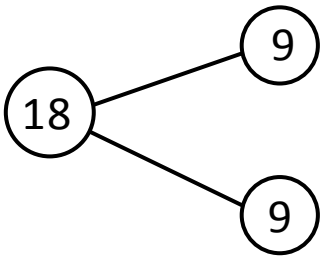

a) 10 + 6 = 16

b) 9 + 9 = 18

c) 15

d) 12

e) 6

edubuzzkids.com © 2013. All Rights Reserved.